VERIFICA DI SCIENZE: I VIVENTI

1.

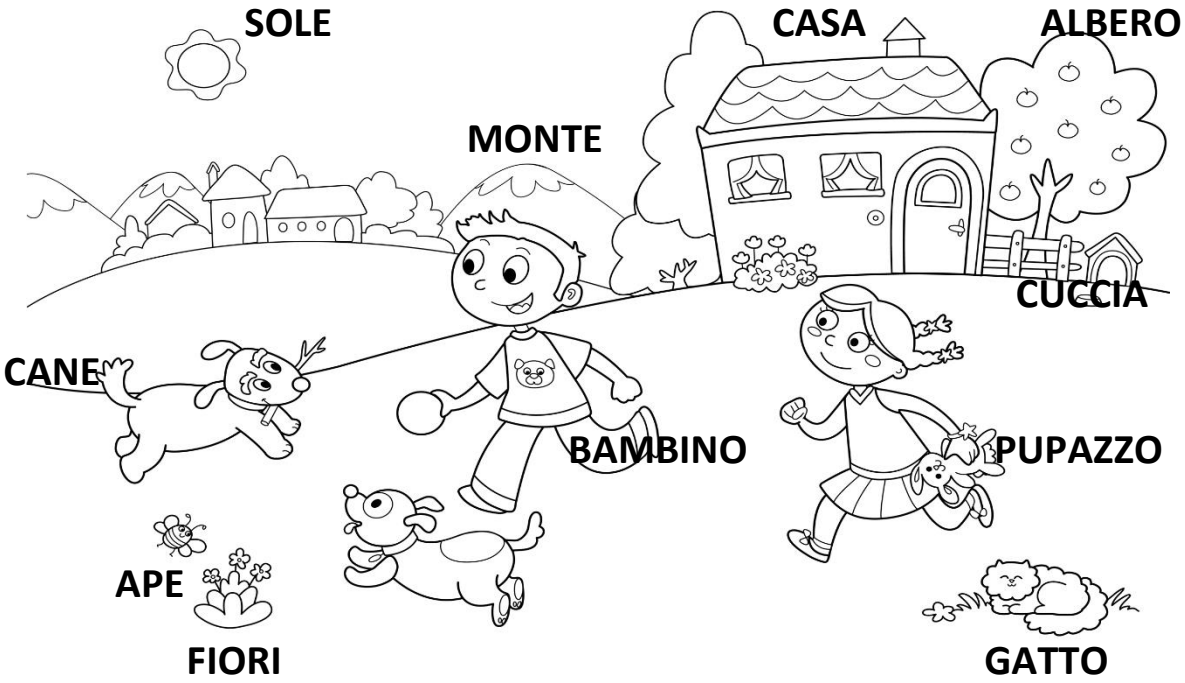

RIPORTA SOTTO NELLA GIUSTA COLONNA I VIVENTI E I NON VIVENTI

VIVENTI	NON VIVENTI
……	……
……	……
……	……
……	……

2. RIORDINA IL CICLO DI VITA DI UN VIVENTE

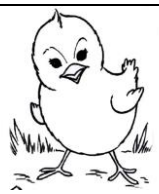 CRESCE	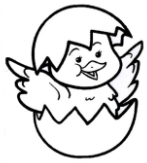 NASCE	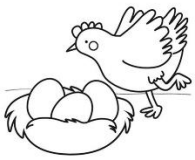 SI RIPRODUCE	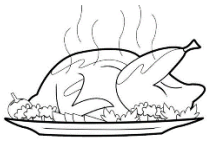 MUORE	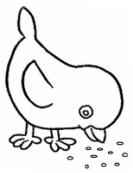 SI NUTRE